Name:_____ Date:_____

Maths: Addition

1	2	3	4	5	6	7	8	9	10

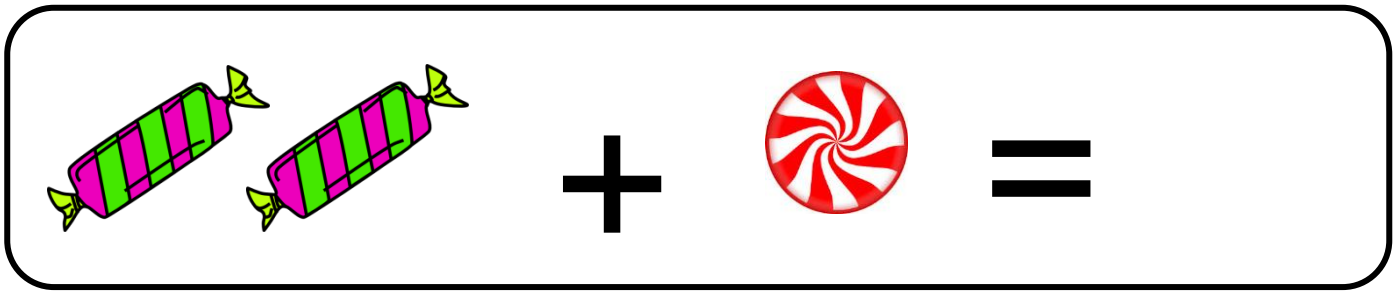

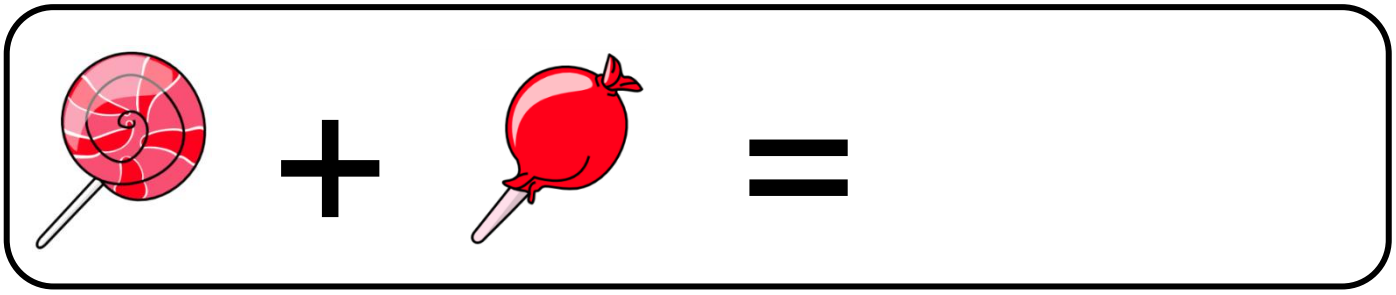

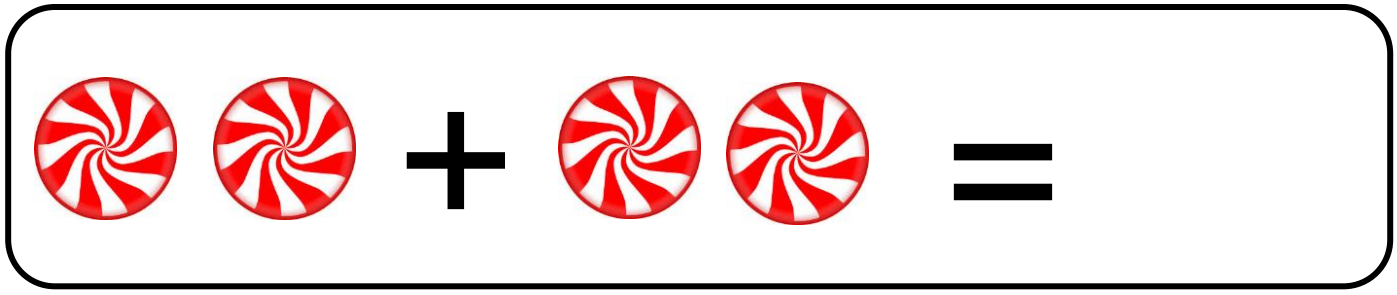

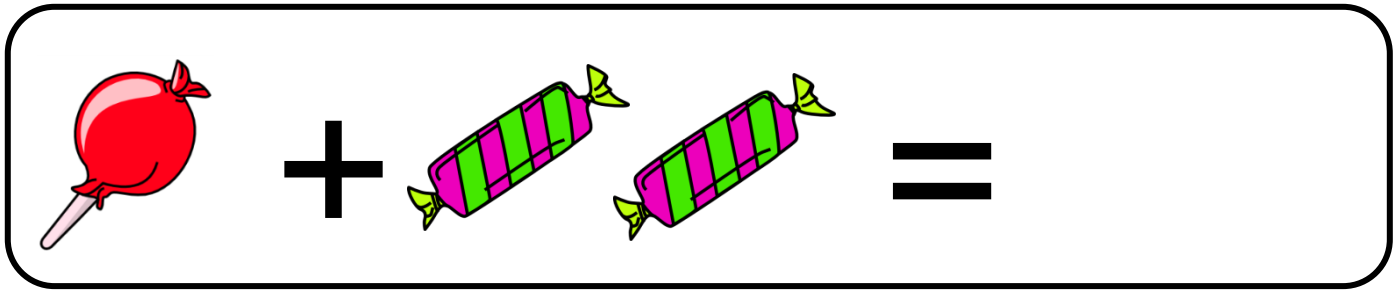

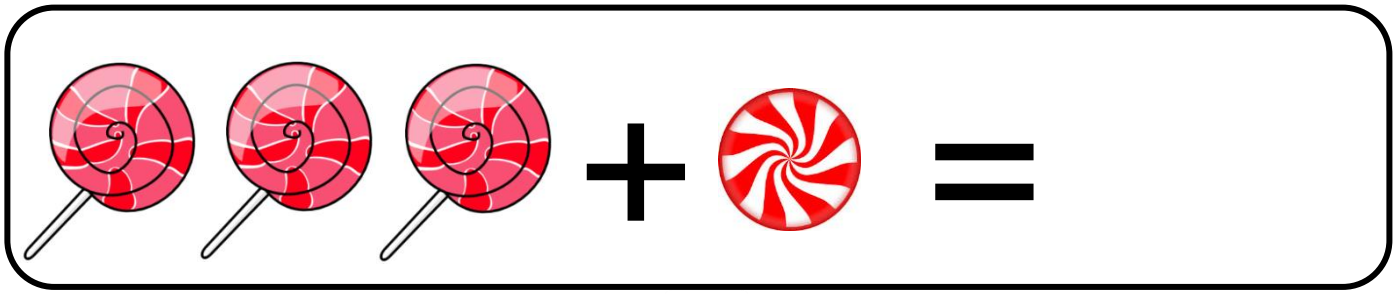

Can you add up the sweets?

Name:_____ Date:_____

Maths: Addition

1	2	3	4	5	6	7	8	9	10

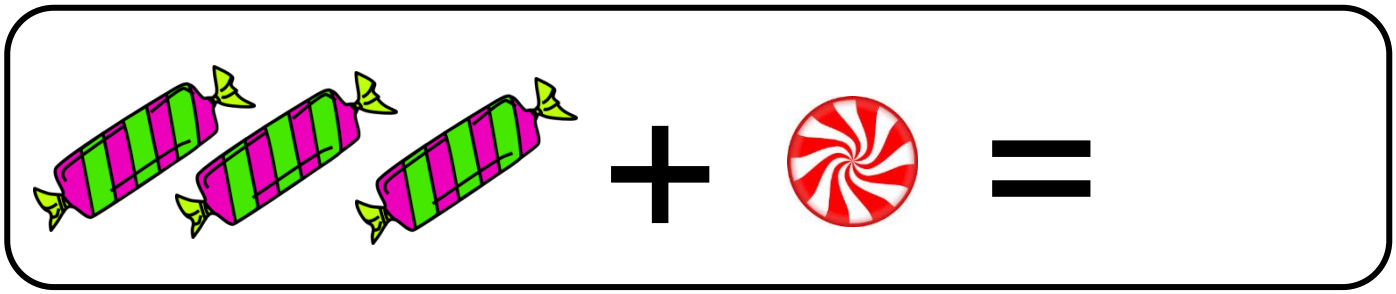

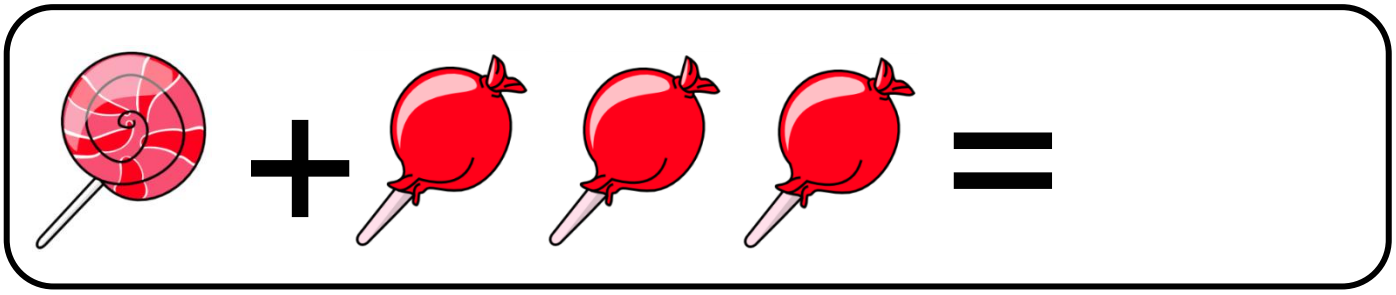

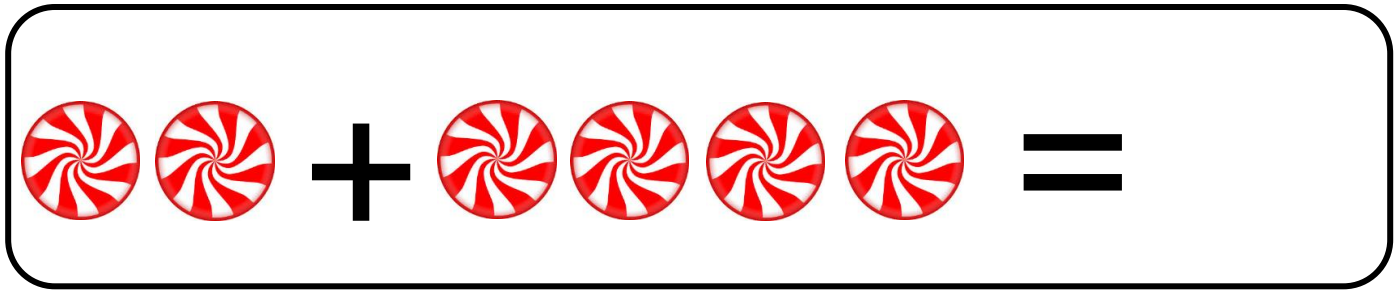

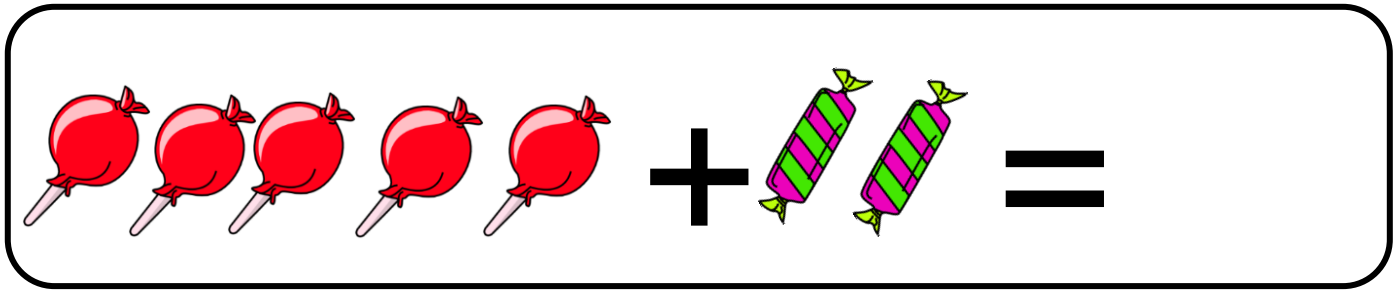

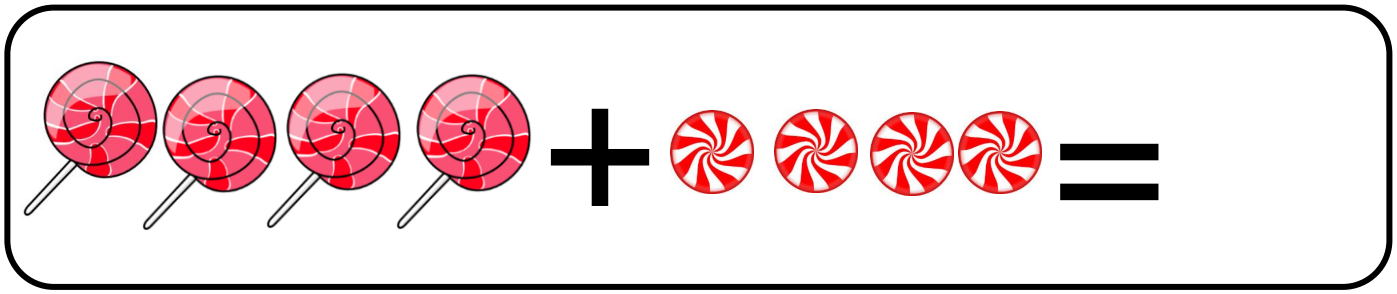

Can you add up the sweets?

Name:_____ Date:_____

Maths: Addition

1	2	3	4	5	6	7	8	9	10

Can you add up the sweets? Can you write the number sentences?

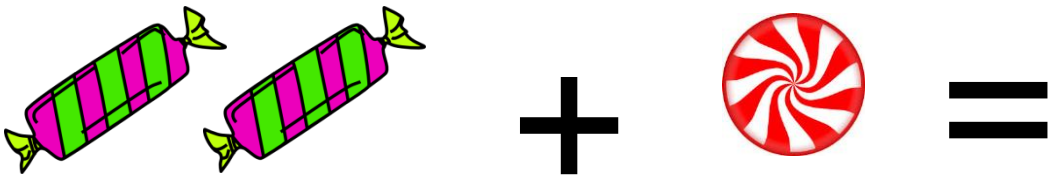

2 + 1 = 3

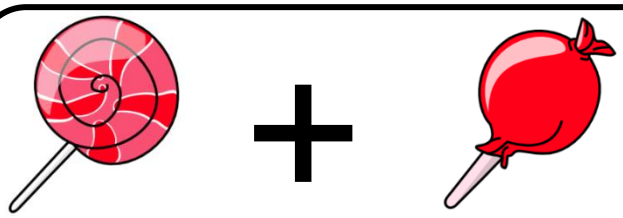

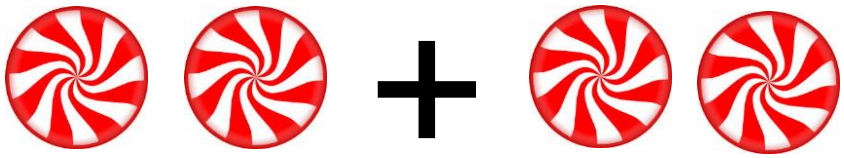

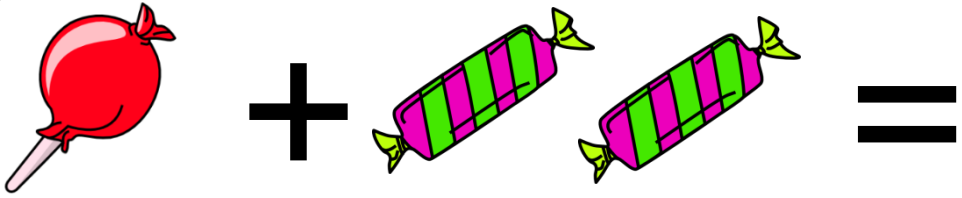

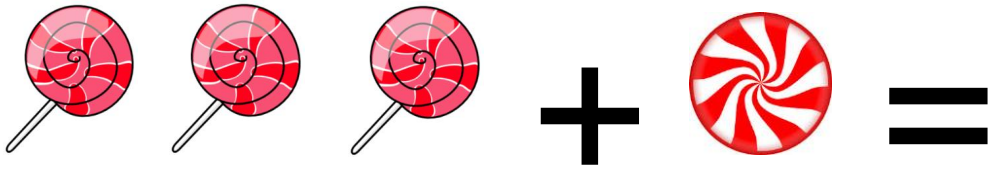

Name:_____ Date:_____

Maths: Addition

1	2	3	4	5	6	7	8	9	10

Can you add up the sweets? Can you write the number sentences?

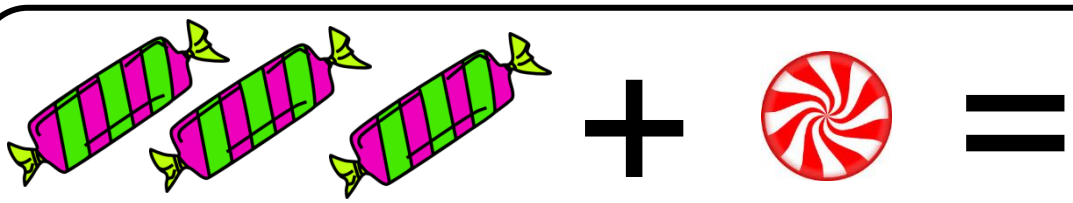

3 + 1 = 4

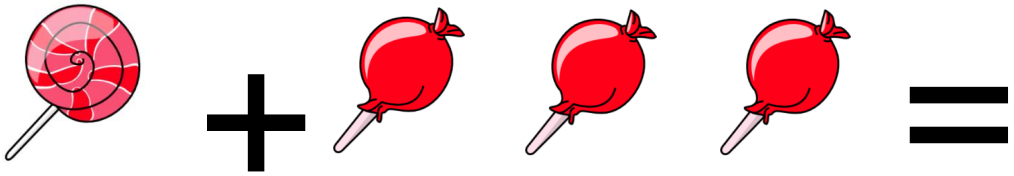

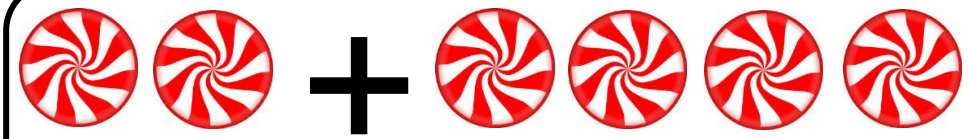

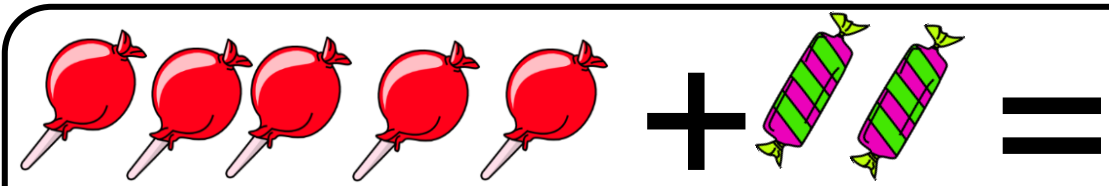

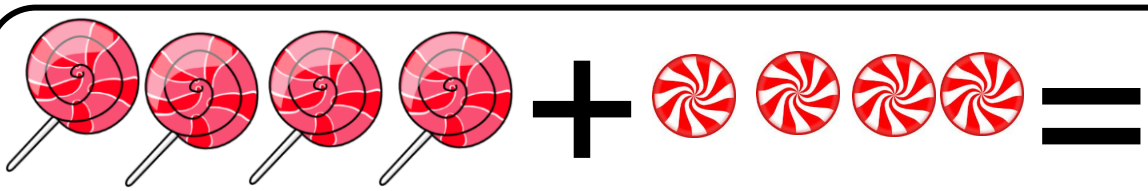