Name:_____ Date_____

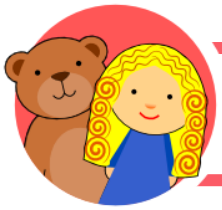

Addition

1	2	3	4	5

Add the blue and red bowls to find how many bowls we have altogether.

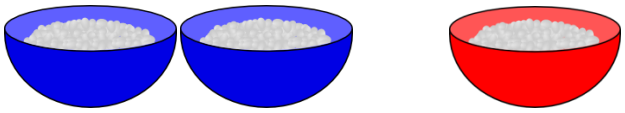

☐ + ☐ = ☐

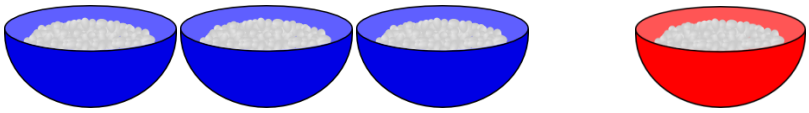

☐ + ☐ = ☐

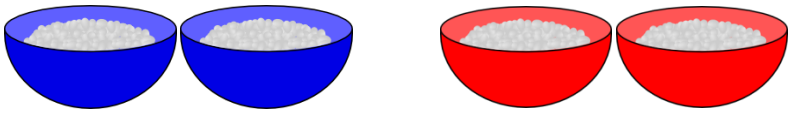

☐ + ☐ = ☐

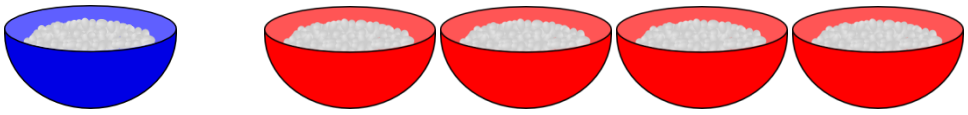

☐ + ☐ = ☐

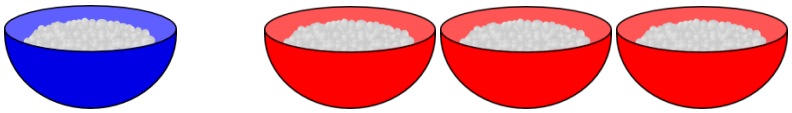

☐ + ☐ = ☐

Name:_____ Date_____

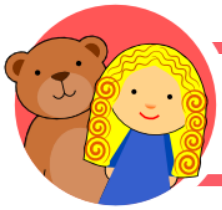

Addition

1	2	3	4	5	6	7	8	9	10

Add the blue and red bowls to find how many bowls we have altogether.

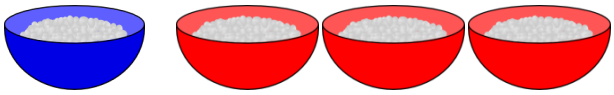

☐ + ☐ = ☐

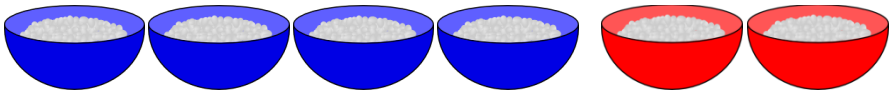

☐ + ☐ = ☐

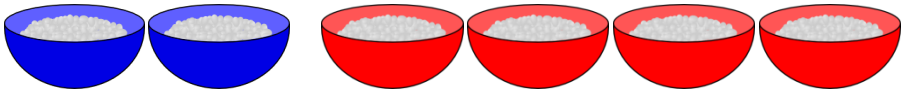

☐ + ☐ = ☐

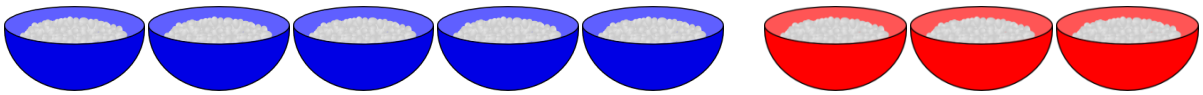

☐ + ☐ = ☐

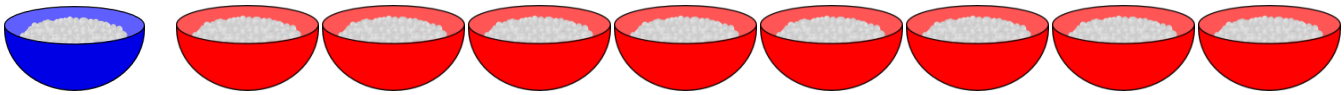

☐ + ☐ = ☐